Which Does Not Belong?

In each set of four shapes, which does not belong? Why not?

Can you make an argument for more than one shape in each set? For any shape?

Set A

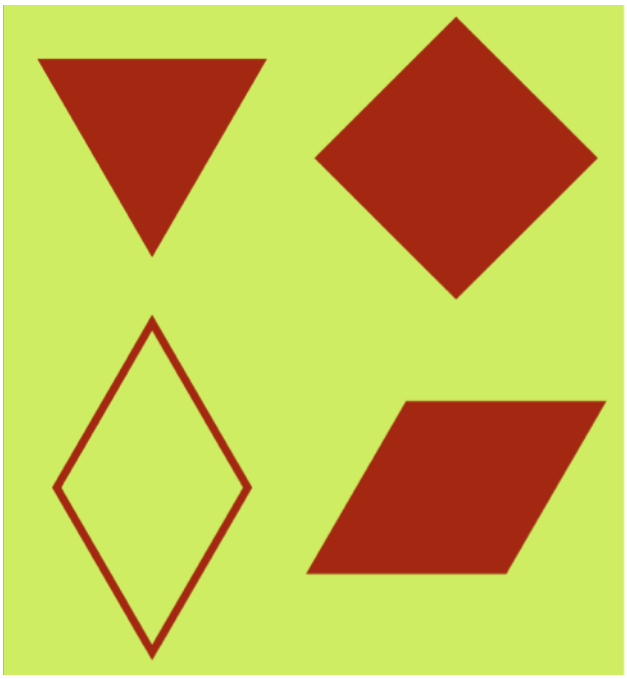

Set B

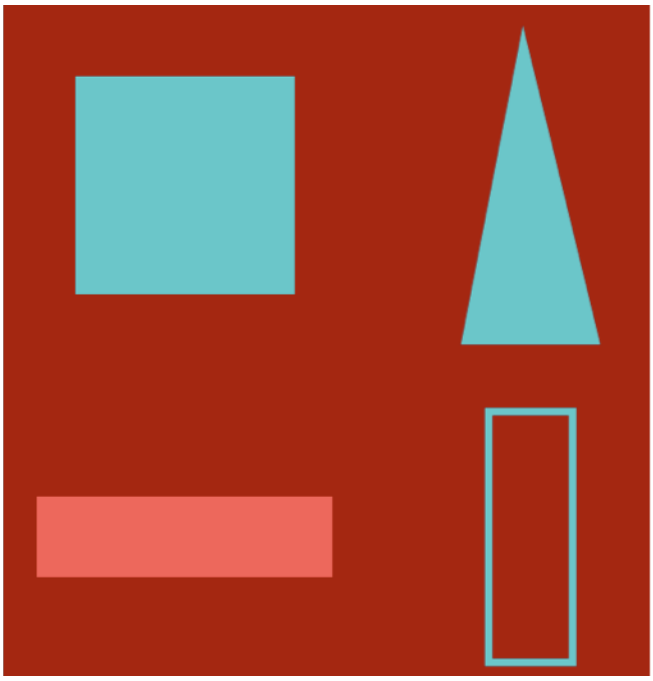

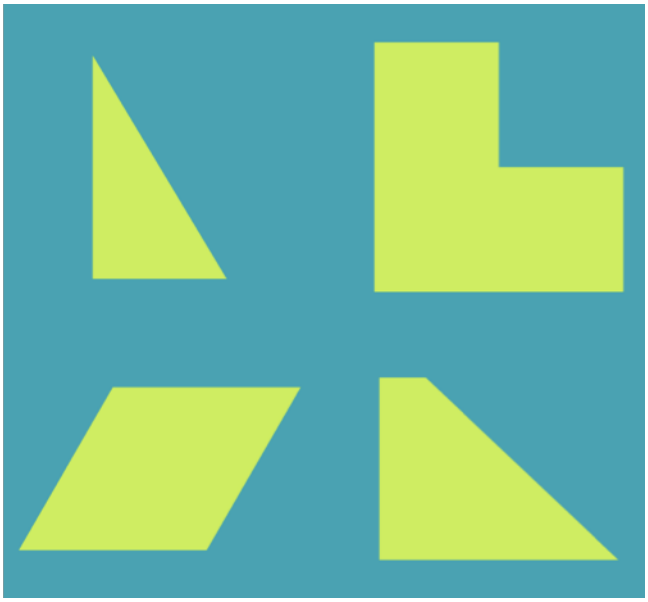

Set C

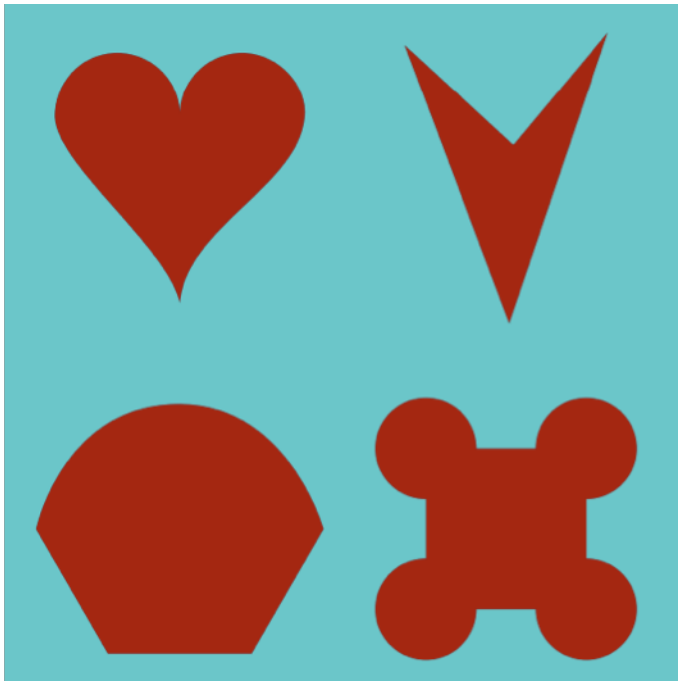

Set D

From Christopher Danielson's shape book at http://tinyurl.com/BetterShapeBook.